Bouncing a ball

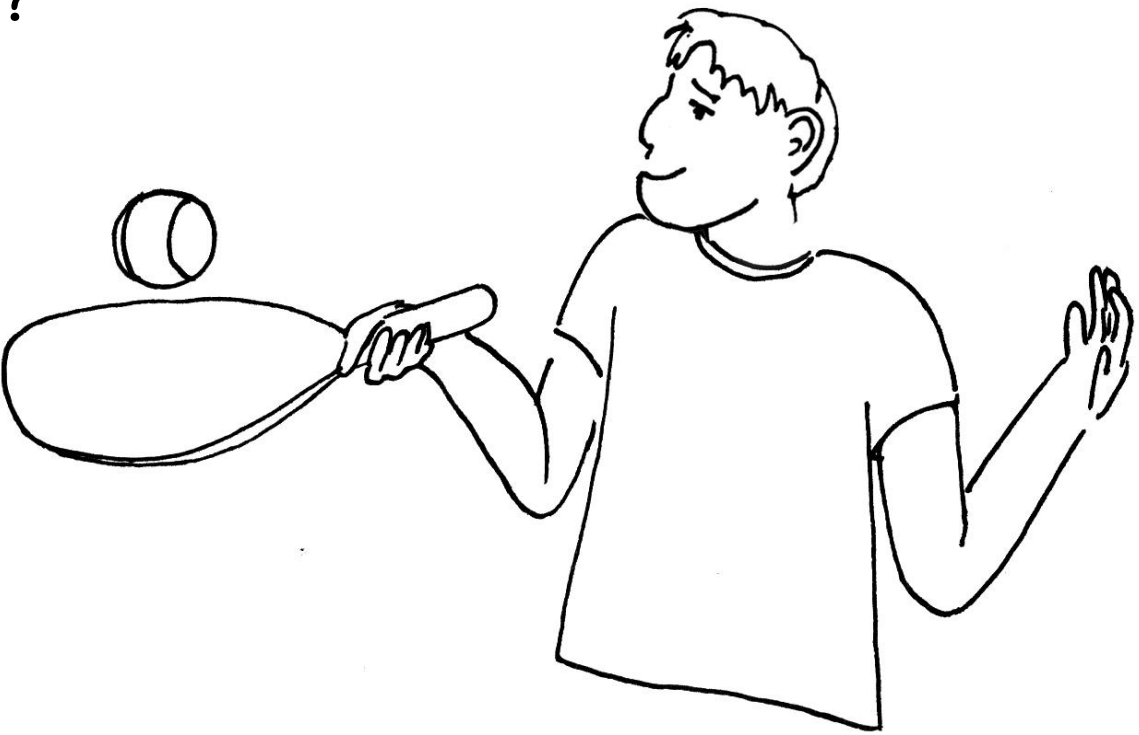

In which direction will the ball move?

Is it a lever or a slider?

© Copyright Kapow! 2017

Bouncing a ball

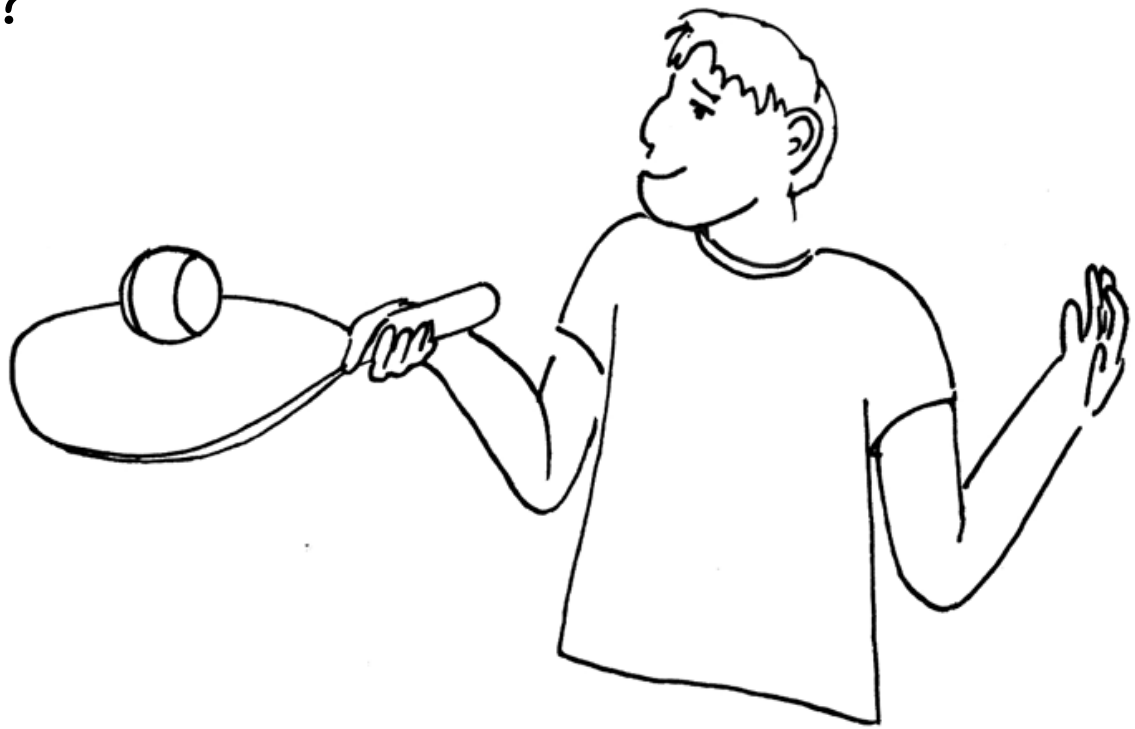

In which direction will the ball move?

Is it a lever or a slider?

© Copyright Kapow! 2017

A boat moving across a lake...

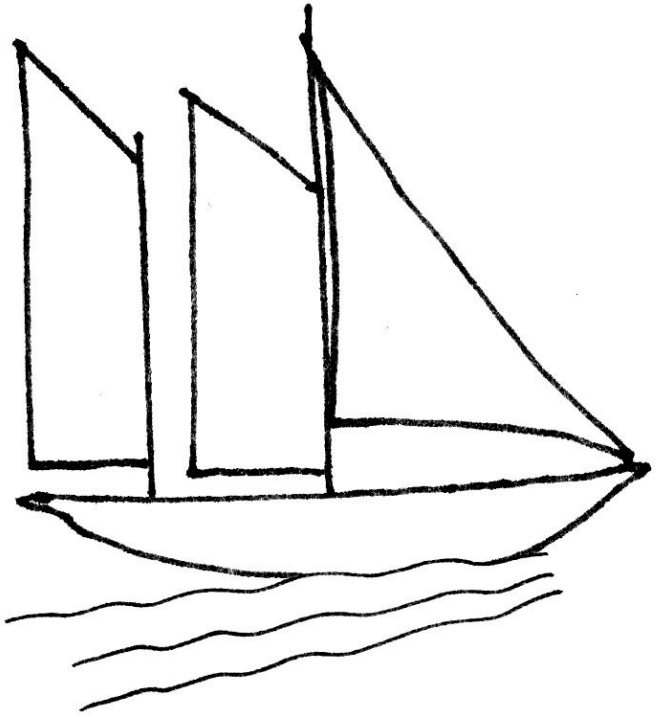

In which direction will the boat move?

Is it a lever or a slider?

© Copyright Kapow! 2017

A boat moving across a lake...

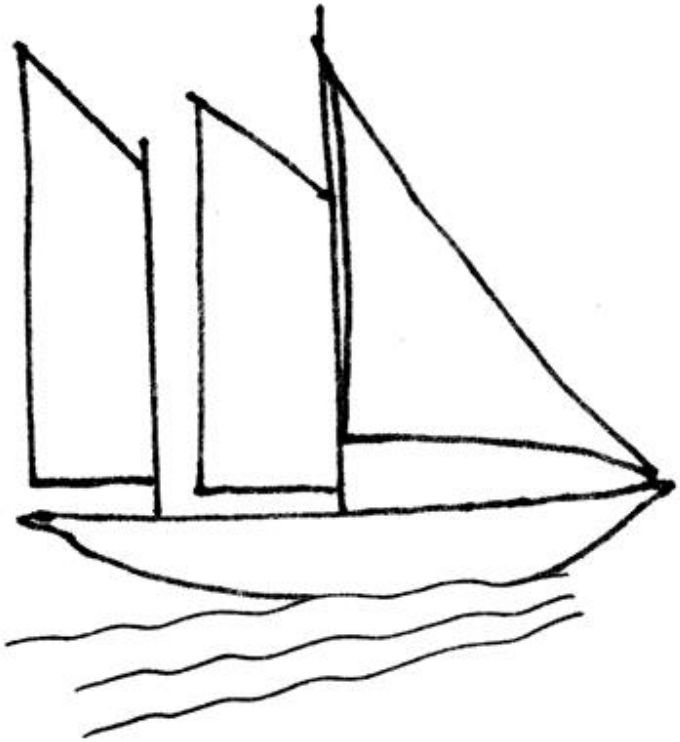

In which direction will the boat move?

Is it a lever or a slider?

© Copyright Kapow! 2017

A monkey climbing a tree...

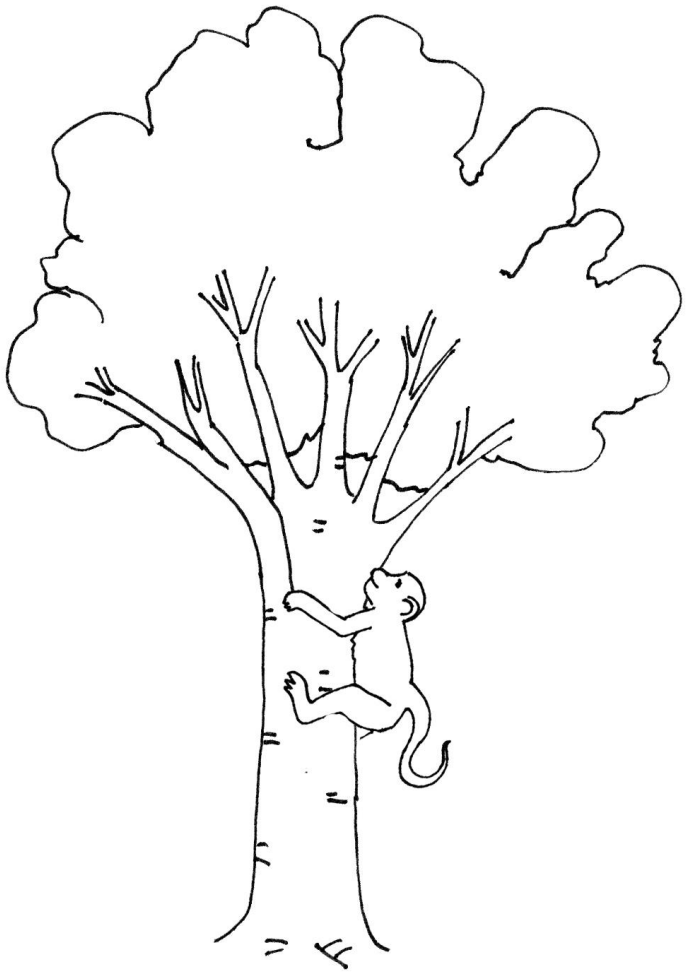

In which direction will the monkey move?

Is it a lever or a slider?

© Copyright Kapow! 2017

A monkey climbing a tree...

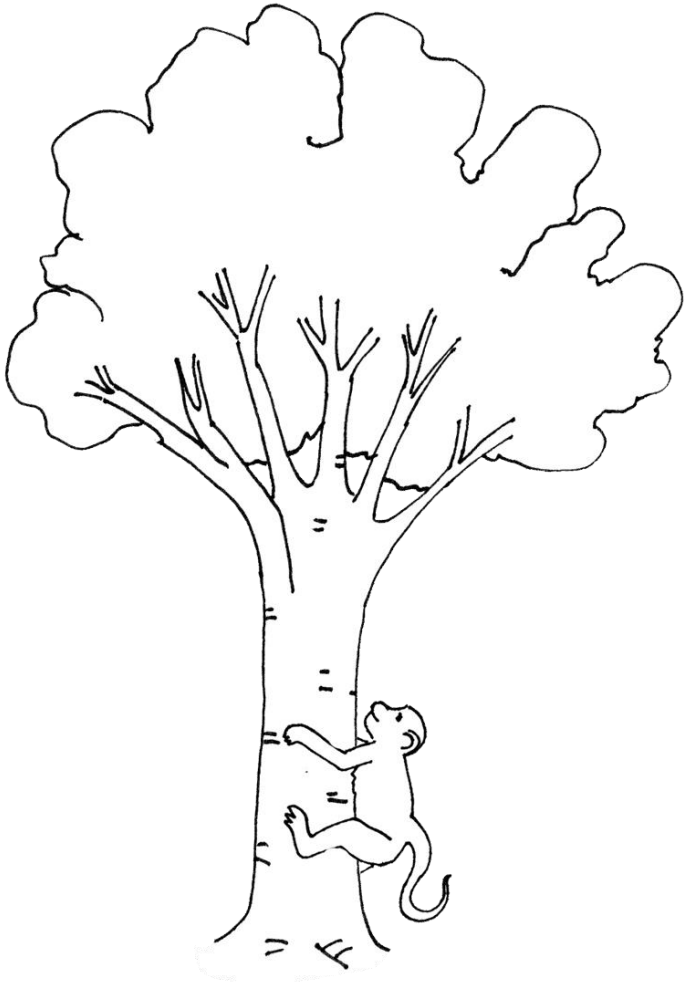

In which direction will the monkey move?

Is it a lever or a slider?

© Copyright Kapow! 2017