# 3D shapes worksheet

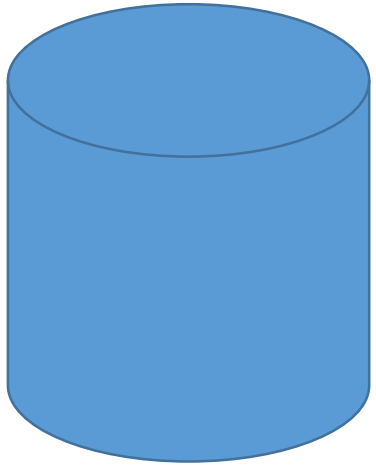

Cylinder

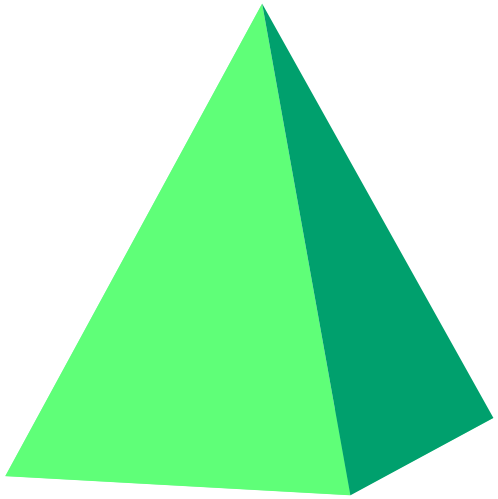

pyramid

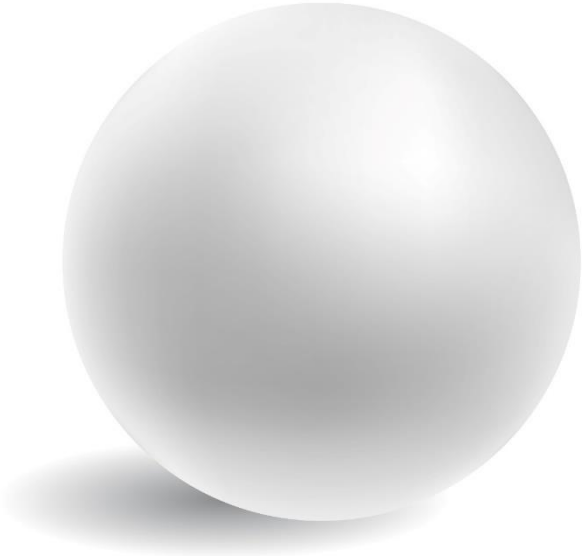

sphere

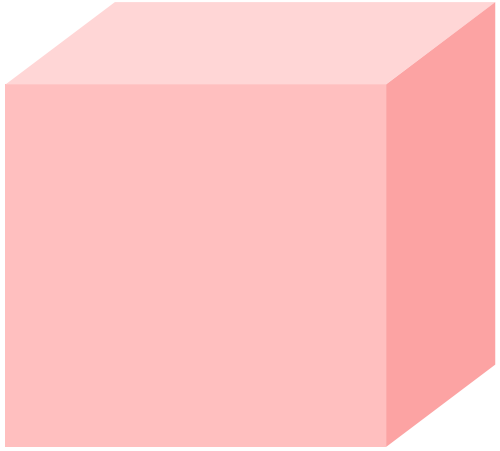

cuboid

© Kapow Primary™ 2020

# 3D shapes worksheet

| Shape | How high was the card tilted before the shape toppled? (centimetres) |
|---|---|
| Sphere | |
| Cuboid | |
| Pyramid | |
| Cylinder | |

© Kapow Primary™ 2020